Group Quiz 3

Answer Key

Group Number: Names:

Date:

Show all work. If you don't have enough room on this document, you can add pages.

(1)

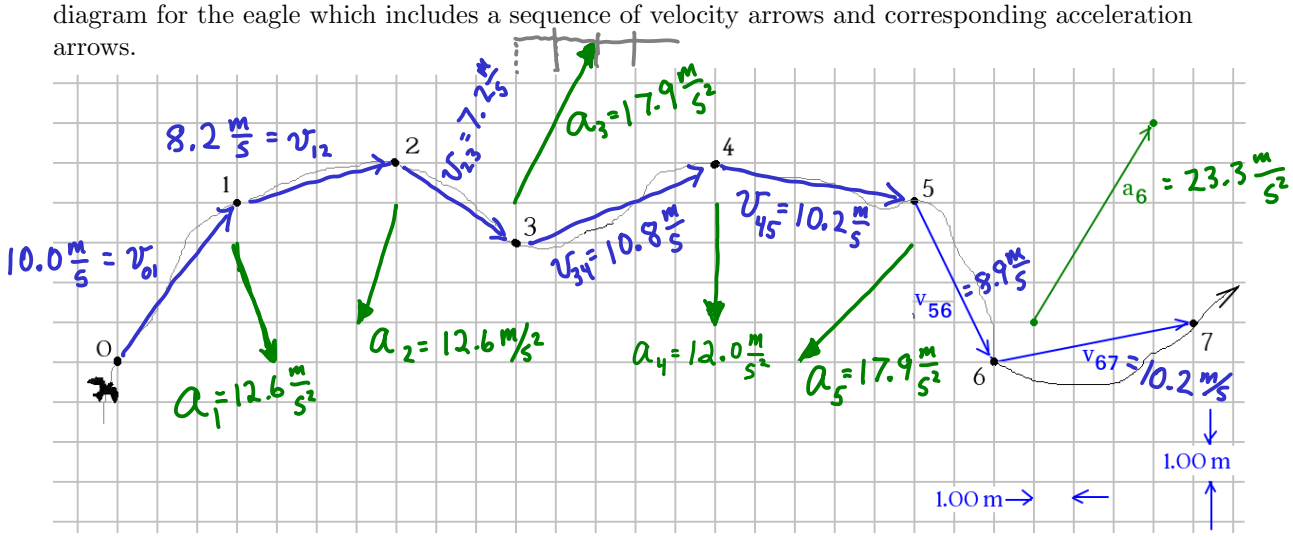

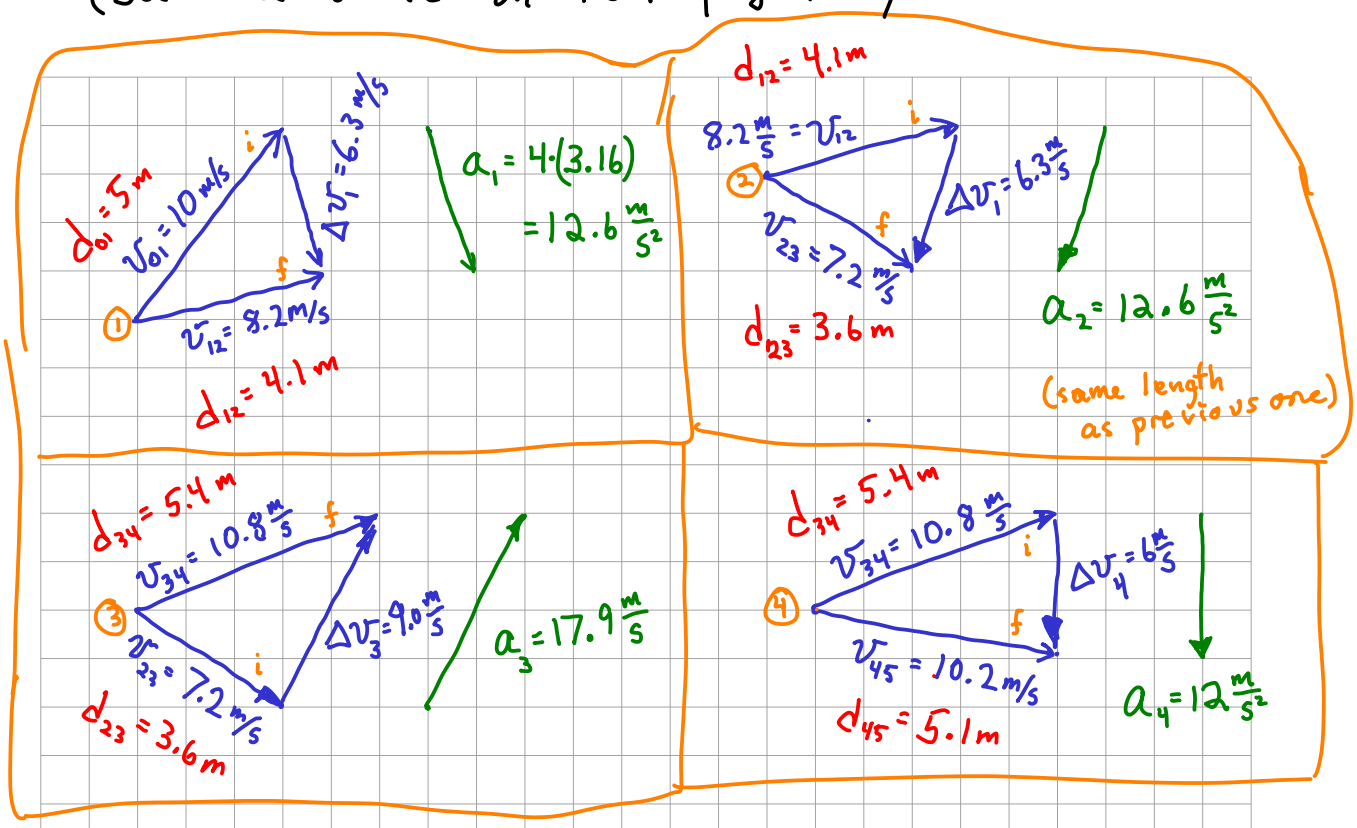

[15 total] An eagle is flying in the air and viewed form the side as shown below. Its location is marked and numbered at equal-time positions. The time between dots is one-half of a second $\boxed{(\Delta t) = 0.500\,\mathrm{s}}$ and the grid shows one-meter squares $1.00\,\mathrm{m} \times 1.00\,\mathrm{m}$. Our goal is to construct a quantitative motion diagram for the eagle which includes a sequence of velocity arrows and corresponding acceleration arrows.

Each group is asked to complete two sets of computations:

Group	Assigned interval	
1	$0 \to 1 \to 2$	$1 \to 2 \to 3$
2	$1 \to 2 \to 3$	$2 \to 3 \to 4$
3	$2 \to 3 \to 4$	$3 \to 4 \to 5$
4	$3 \to 4 \to 5$	$4 \to 5 \to 6$

Several sheets of graph paper are included in this file. For each result you must clearly represent the magnitude and direction of the desired quantities. A graphic representation of the directions is acceptable. A model solution for $5 \to 6 \to 7$ is provided on the last page. Use a similar notation. Notice the scales for displacement, velocity, and acceleration; and the use of color.

/4 **(1.a)** Determine the magnitude and direction of the displacements for your sets of points.

/6 **(1.b)** Determine the magnitude and direction of the velocities and changes in velocity for your sets of points.

/3 **(1.c)** Determine the magnitude and direction of the accelerations for your sets of points.

/2 **(1.d)** When complete, draw corresponding labeled arrows for your sets of points in the figure above. The model solution for $5 \to 6 \to 7$ is done.

(See the scale on next page.)

point 5 on next page

Group Quiz 3

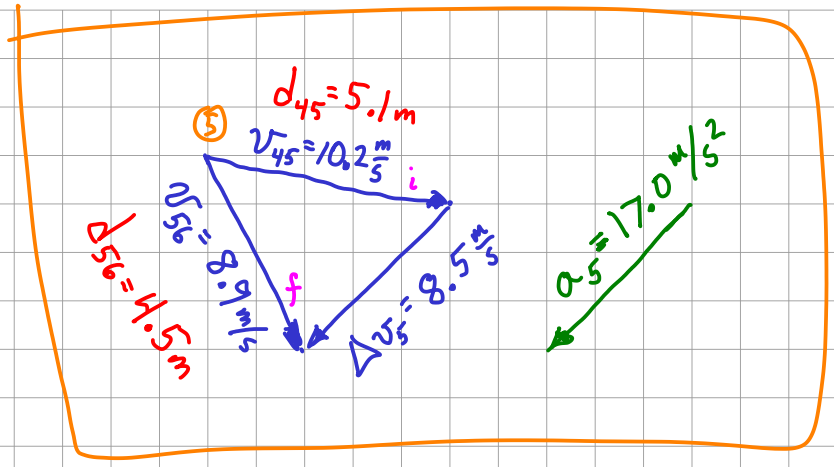
5
$d_{45} = 5.1\,m$
$v_{45} = 10.2\,\frac{m}{s}$
i
$v_{56} = 8.9\,\frac{m}{s}$
$d_{56} = 4.5\,m$
f
$v_5 = 8.5\,\frac{m}{s}$
$a_5 = 17.0\,\frac{m}{s^2}$

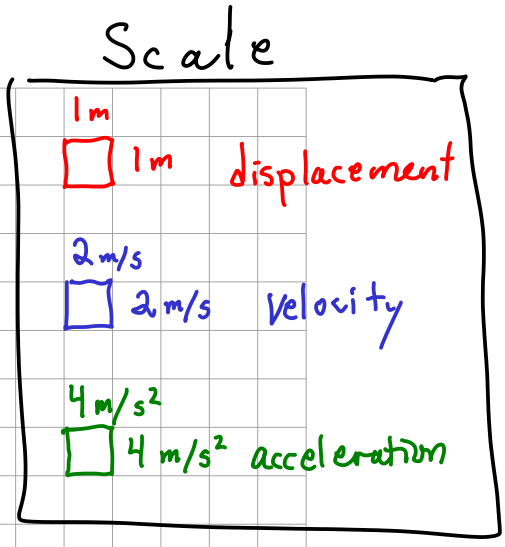
Scale
1 m
1 m
displacement
2 m/s
2 m/s
velocity
4 m/s²
4 m/s²
acceleration

Model Solution for Points 5 → 6 → 7

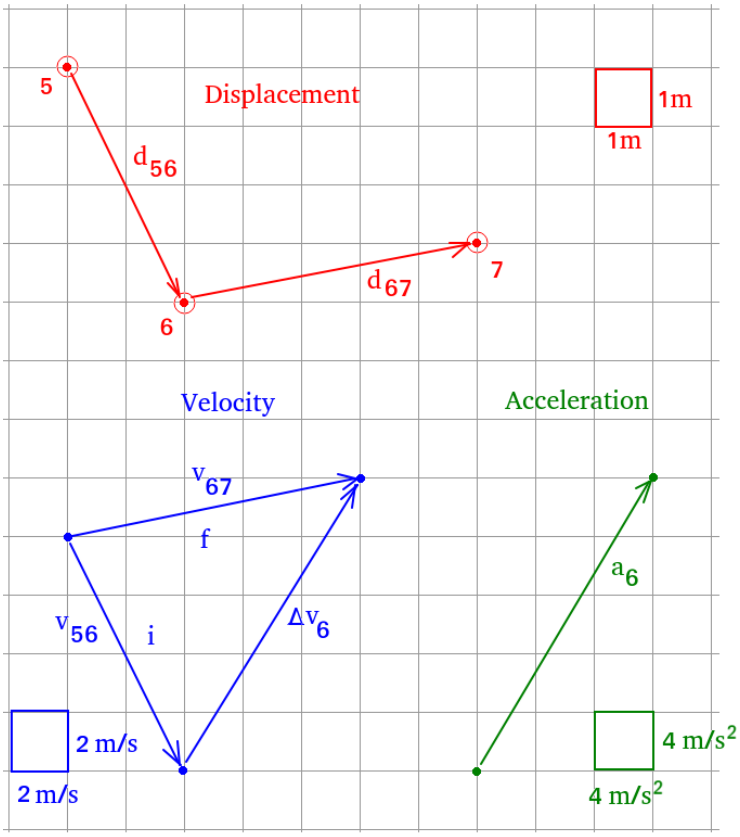

Displacement:

$$d_{56} = \sqrt{(2)^2 + (4)^2} = 4.47\,\mathrm{m}$$

$$d_{67} = \sqrt{(5)^2 + (1)^2} = 5.10\,\mathrm{m}$$

Velocity:

$$v_{56} = \frac{d_{56}}{\Delta t} = \frac{(4.47)}{(0.500)} = 8.94\,\mathrm{m/s}$$

$$v_{67} = \frac{d_{67}}{\Delta t} = \frac{(5.10)}{(0.500)} = 10.20\,\mathrm{m/s}$$

$$\Delta v_6 = \sqrt{(2 \cdot 3)^2 + (2 \cdot 5)^2} = 11.66\,\mathrm{m/s}$$

Acceleration:

$$a_6 = \frac{\Delta v_6}{\Delta t} = \frac{(11.66)}{(0.500)} = 23.3\,\mathrm{m/s^2}$$